Name _____

Choose the correct answer.

1. At Fairview Elementary School, 9% of the students are left-handed. What is 9% written as a decimal?

(A) 90.0

(B) 9.0

(C) 0.9

(D) 0.09

2. In the voting for mayor, Candidate Russell received 0.8 of the votes. What is 0.8 written as a percent?

(A) 800%

(B) 80%

(C) 8%

(D) 0.8%

3. In the word MISSISSIPPI, what is the ratio of letter P's to letter I's?

(A) 2 to 4

(B) 4 to 2

(C) 4 to 11

(D) 2 to 11

4.

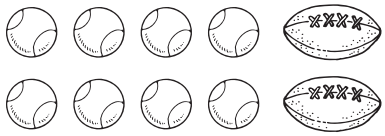

The picture shows a collection of eight baseballs and two footballs. What is the ratio of footballs to the total number of baseballs and footballs?

(A) 2 to 8

(B) 8 to 2

(C) 2 to 10

(D) 8 to 10

GO ON

© Houghton Mifflin Harcourt Publishing Company

Name _____

5.

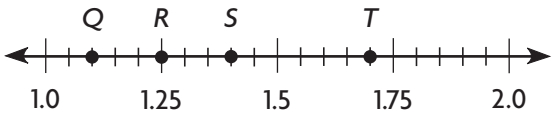

Toby ran a 10-kilometer race in $1\frac{2}{5}$ hours. Which point on the number line represents his time?

(A) point Q

(B) point R

(C) point S

(D) point T

6. The lengths of four snakes are given.

Snake	1	2	3	4
Length (meters)	0.4	$\frac{1}{5}$	$\frac{1}{6}$	0.08

How long is the longest snake?

(A) 0.4 meter

(B) $\frac{1}{5}$ meter

(C) $\frac{1}{6}$ meter

(D) 0.08 meter

7. At tryouts for the track team, Blake ran 40 yards in 5 seconds. What was his average speed?

(A) $\frac{1}{8}$ yard per second

(B) 8 yards per second

(C) 45 yards per second

(D) 200 yards per second

8. On a business trip, Corinne drove 200 miles at an average speed of 50 miles per hour. How long did the trip take?

(A) 0.25 hour

(B) 4 hours

(C) 50 hours

(D) 150 hours

GO ON

© Houghton Mifflin Harcourt Publishing Company

Name _____

9. Members of the Canoe Club paddled at an average rate of 8 kilometers per hour for 4 hours. How far did they travel?

Ⓐ 0.5 kilometer

Ⓑ 2 kilometers

Ⓒ 12 kilometers

Ⓓ 32 kilometers

10. The ratio of girls to boys in the school orchestra is 15 to 10. Which ratio is equivalent to 15 to 10?

Ⓐ 10 to 5

Ⓑ 10 to 15

Ⓒ 12 to 8

Ⓓ 32 to 24

11. Four of every 9 boxes of Crispy Critters cereal contain a prize. There are 54 boxes of Crispy Critters on the shelf at the grocery store. How many of the boxes would you expect to contain a prize?

Ⓐ 6

Ⓑ 24

Ⓒ 27

Ⓓ 45

12. Jorge got a hit $\frac{8}{25}$ of the times that he batted. What percent of the times did he get a hit?

Ⓐ 8%

Ⓑ 16%

Ⓒ 32%

Ⓓ 64%

GO ON

© Houghton Mifflin Harcourt Publishing Company

Name _____

Write the correct answer.

13. In a survey, 80 percent of those surveyed had at least one brother or sister. What fraction of those surveyed had at least one brother or sister? Write your answer in simplest form.

_____

14. In a survey, $\frac{7}{20}$ of the students in fifth grade said their family buys organic vegetables. What decimal represents the portion of students whose families buy organic vegetables?

_____

15. It took Francisco 60 minutes to walk from his house to his grandmother's house. What is 60 written as a product of factors greater than 1? Each factor can have only 1 and itself as factors.

_____

16. There are 225 students in the fifth grade. What is 225 written as a product of factors greater than 1? Each factor can have only 1 and itself as factors.

_____

GO ON

© Houghton Mifflin Harcourt Publishing Company

Name _____

17. Four pieces of rope measure 2.4 meters, $2\frac{1}{4}$ meters, 2.35 meters, and $2\frac{1}{3}$ meters in length. How long is the longest piece?

_____

18. Four pitchers contain the amounts of milk given.

Pitcher	1	2	3	4
Amount of Milk (gallons)	$\frac{4}{5}$	$\frac{3}{4}$	0.85	0.7

If the amounts were located on a number line, which would be farthest to the left?

_____

19. Two friends shared $\frac{3}{4}$ gallon of ice cream equally. What fraction of a gallon did each friend get?

_____

20. Four students spoke to the Parents Club for a total of $\frac{2}{3}$ hour. Each student spoke for the same amount of time. How long did each student speak?

_____

GO ON

© Houghton Mifflin Harcourt Publishing Company

Name _____

21. Blythe shaded 4 columns and 3 single squares of a 100-square grid to represent the portion of days that it rained last year. What percent of the grid did she **not** shade?

_____

22. Marcus shaded 47% of a 100-square grid to represent the portion of students in his school who are involved in after-school activities. Did he shade *close to none*, *close to one-quarter*, *close to half*, or *close to all* of the squares?

_____

23. Petra typed a 4-page report in 48 minutes. What was Petra's unit rate of typing per page?

_____

24. A company manufactured 250 plastic toys in 5 hours. What was the unit rate of manufacturing the toys per hour?

_____

25. A sales clerk earns $36 in 4 hours. What is the unit rate for working as a sales clerk per hour?

_____

STOP

© Houghton Mifflin Harcourt Publishing Company

Name _____

Choose the correct answer.

1. The inequality $h \geq 54$ represents the height requirement, in inches, for people who wish to ride the Whirlybird at Grover Beach Park. Which height h does **not** satisfy the requirement?

(A) 50

(B) 54

(C) 62

(D) 74

2. A sign in an elevator says "Maximum total weight 800 pounds." Which inequality represents all the possible weights w that are allowed on the elevator?

(A) $w > 800$

(B) $w \leq 800$

(C) $w \geq 800$

(D) $w < 800$

3. In the last three basketball games, Paula has scored 21, 25, and 15 points p. Which inequality does **not** describe the numbers of points she has scored?

(A) $p > 21$

(B) $p \leq 25$

(C) $p < 30$

(D) $p \geq 10$

4. The number of cans that each student in Mrs. Silva's class collected for the canned food drive is shown.

Number of Cans Collected
18, 27, 12, 22, 13, 29, 17, 22, 24, 14, 28, 17

Which of the following are reasonable intervals for a histogram of the data?

(A) 6–10, 11–15, 16–20, 21–25

(B) 11–15, 16–20, 21–25, 26–30

(C) 16–20, 21–25, 26–30, 31–35

(D) 6–10, 11–15, 16–20, 21–25, 26–30, 31–35

GO ON

© Houghton Mifflin Harcourt Publishing Company

5. The intervals in a histogram are 1–5, 6–10, 11–15, and 16–20. Which of the following could be the data in the histogram?

(A) 5, 6, 6, 6, 9, 9, 14, 21, 24, 25

(B) 0, 2, 2, 5, 7, 9, 15, 15, 16, 17

(C) 2, 4, 5, 6, 6, 11, 13, 13, 16, 17

(D) 3, 7, 8, 9, 9, 13, 14, 15, 19, 26

6. Which situation is **best** represented by the integer $^{-}45$?

(A) earnings of $45 at a job

(B) spending $45 on clothes

(C) gaining 45 points in a game

(D) an elevation of 45 feet above sea level

7. If the integer $^{+}50$ represents an elevation of 50 feet above sea level, what does 0 represent?

(A) an elevation of 100 feet above sea level

(B) an elevation of 50 feet below sea level

(C) sea level

(D) an elevation of 25 feet below sea level

8.

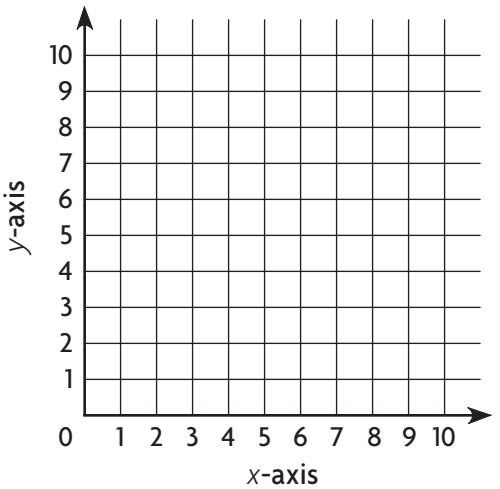

On a coordinate grid, the vertices of Marie's garden are at (0, 8), (5, 2), (0, 2), and (5, 8). What is the shape of the patio?

(A) rectangle

(B) trapezoid

(C) square

(D) rhombus

GO ON

© Houghton Mifflin Harcourt Publishing Company

9.

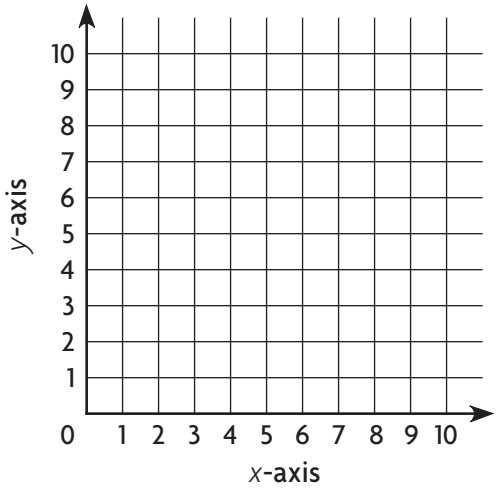

A parallelogram is drawn on a coordinate grid. Three of the coordinates are (3, 6), (5, 3), and (7, 5). Which could **not** be the coordinates of the fourth vertex?

(A) (1, 4)

(B) (6, 1)

(C) (5, 8)

(D) (9, 2)

10. A traffic sign is drawn on a coordinate grid. The vertices of the sign are (2, 2), (5, 8), (0, 5), (5, 2), (2, 8), and (7, 5). What is the shape of the sign?

(A) rectangle

(B) pentagon

(C) hexagon

(D) octagon

11. The prices of 8 sweaters, in dollars, are given.

Sweater Prices (dollars)
30, 41, 36, 31, 28, 43, 28, 35

What is the median of the data?

(A) $28

(B) $33

(C) $34

(D) $35

12. The number of bird species seen by seven birdwatchers is given.

Number of Bird Species
29, 27, 36, 40, 36, 27, 35

What is the mode of the data?

(A) 27 and 36

(B) 27

(C) 36

(D) no mode

GO ON

© Houghton Mifflin Harcourt Publishing Company

Name _____

Write the correct answer.

13. Greg wants to find the median of a set of 9 data items. First, he ordered the items from least to greatest. What should he do next?

_____

_____

14. The basketball team practiced for h hours. The baseball team practiced for 3 more hours than the basketball team. Write an expression that represents the number of hours that the baseball team practiced.

_____

15. The expression $w \times 7$ gives the number of days in w weeks. What is the value of the expression when $w = 14$?

_____

16. There are 3 feet f in a yard. Write an expression that represents the number of yards that are equivalent to f feet.

_____

GO ON

© Houghton Mifflin Harcourt Publishing Company

Name _____

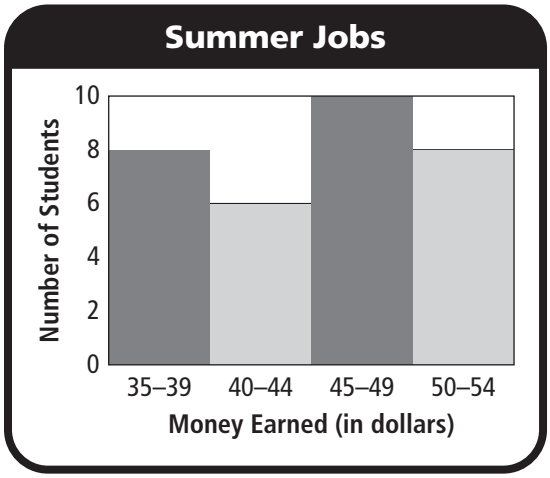

For 17–19, use the histogram.

17. Which interval has the **greatest** frequency?

_____

18. How many students earned **more than** $44?

_____

19. How many students earned between $40 and $44?

_____

20.

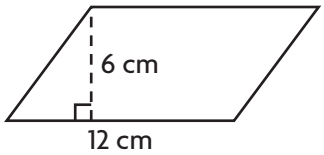

Ursula designed this parallelogram for a T-shirt logo.

What is the area of the logo?

_____

21. A box contains 12 tiles. Each tile is shaped like a parallelogram. Each tile has a base of 9 inches and a height of 5 inches. What is the total area of all the tiles?

_____

GO ON

© Houghton Mifflin Harcourt Publishing Company

Name _____

22. Two parallelogram-shaped pennants have the same area. One has a base of 15 inches and a height of 12 inches. The other has a base of 18 inches. What is its height?

_____

23. Val's test scores are shown.

Val's Test Scores
89, 93, 91, 93, 98, 79, 90, 95, 82

What was her average score?

_____

24. The table gives the number of points Mark scored in his team's first 10 basketball games.

Number of Points Scored					
Games 1–5	8	8	11	7	6
Games 6–10	8	12	11	10	14

How did Mark's average in Games 6–10 compare with his average in Games 1–5?

_____

_____

25. The costs of 6 printers, in dollars, are given. What is the average price?

Cost of Printers (dollars)
163, 159, 156, 176, 159, 195

_____

STOP

© Houghton Mifflin Harcourt Publishing Company